Week 2 Science

January 10-14, 2021

AAAS Teachers – Grade 1

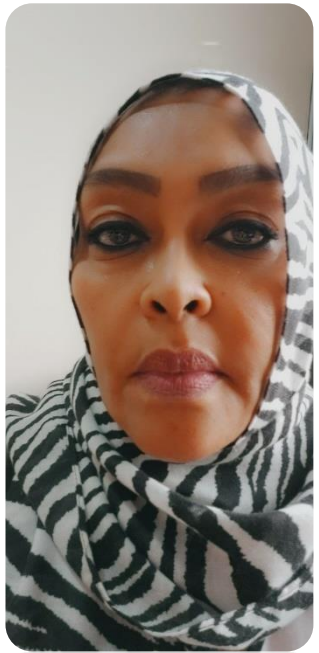

Ms.Mariam
1D

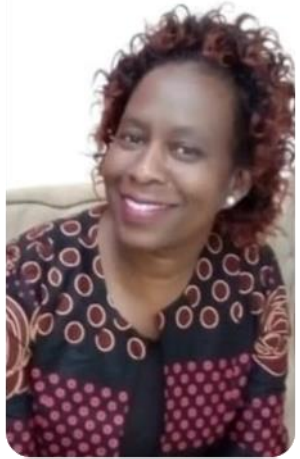

Ms. Rosewitha
1C

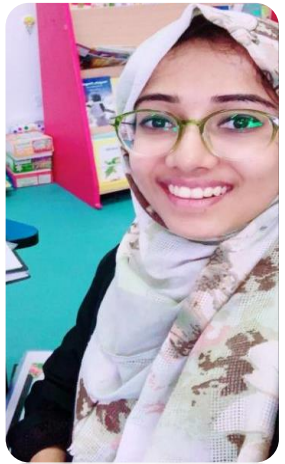

Ms.Ranjitha
1A

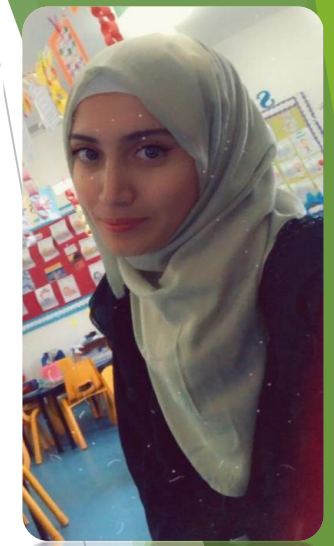

Ms. Salha
1B

AAAS Science Jan 10-14,2021

- **LO:**
- **I will identify the parts of a plant, functions of each part of a plant, and uses of some plants.**

- **SC: I will be successful once I can identify the parts of a plant, functions of each part of a plant, and uses of some plants.**

Starter: Listen to the video and answer the questions.

- https://youtu.be/TD60-3rqPXg

Do you know the parts of plant? Which are they? Observe a real plant from your garden.

Make a video and send it your teacher through class dojo.

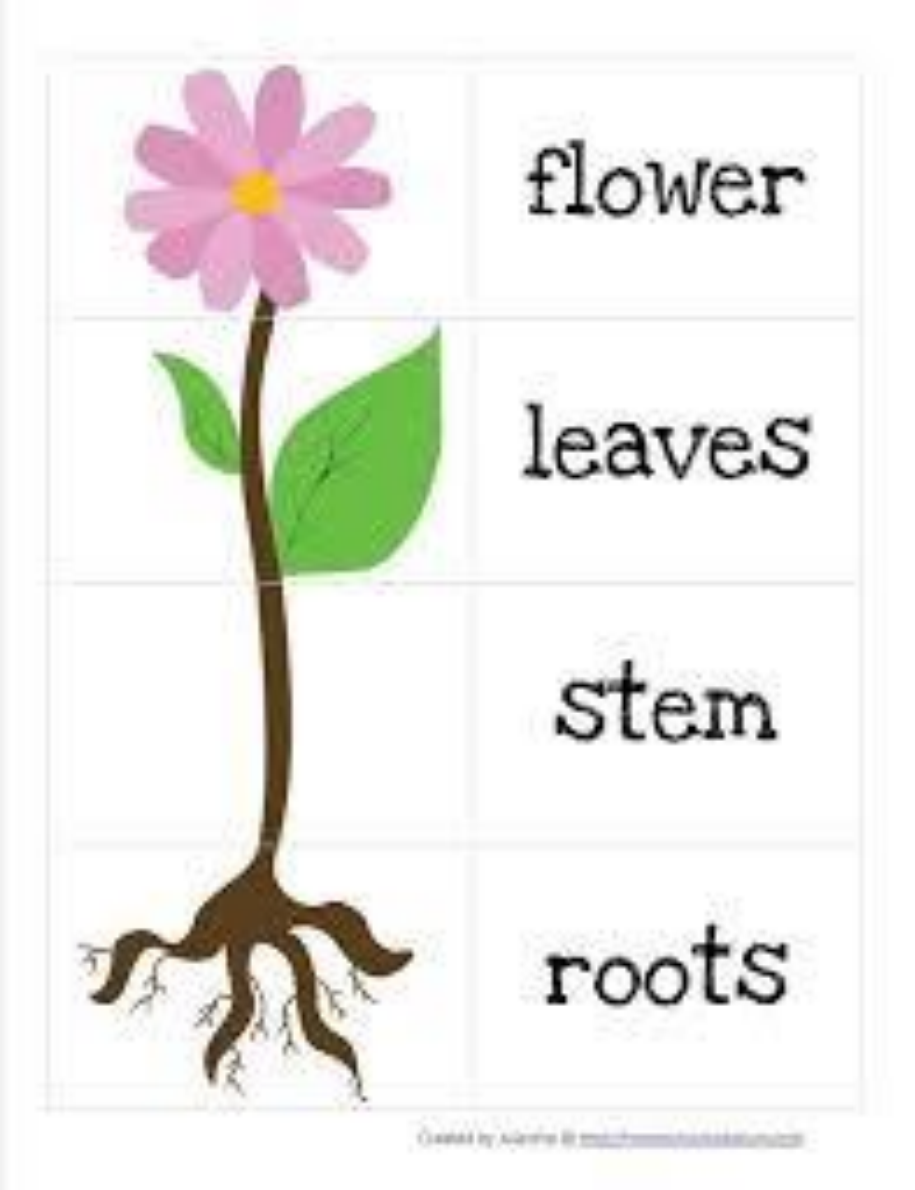

What are the parts of a plant?

Flower
Leaves
Stem
roots

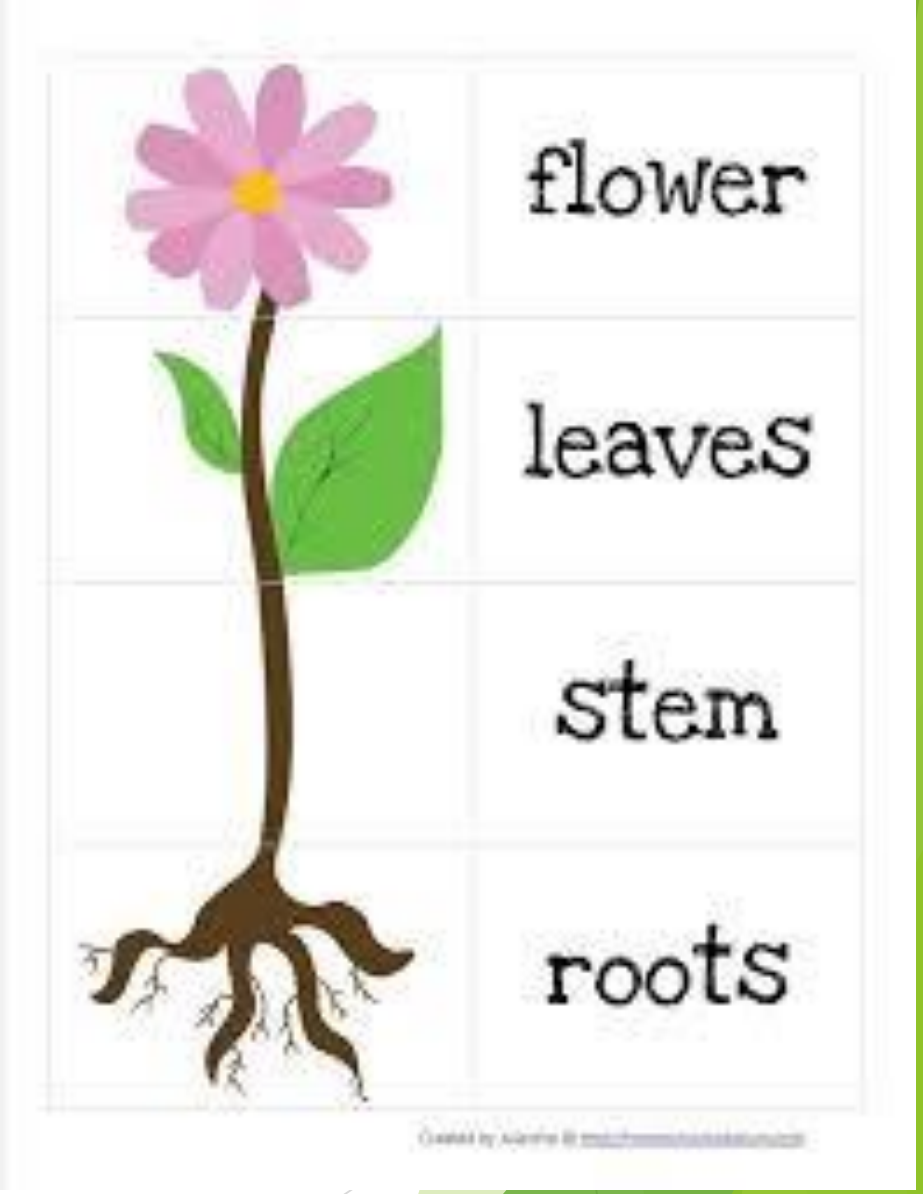

What are the functions of mentioned parts of a plant?

Flower
Leaves
Stem
roots

Taking Root

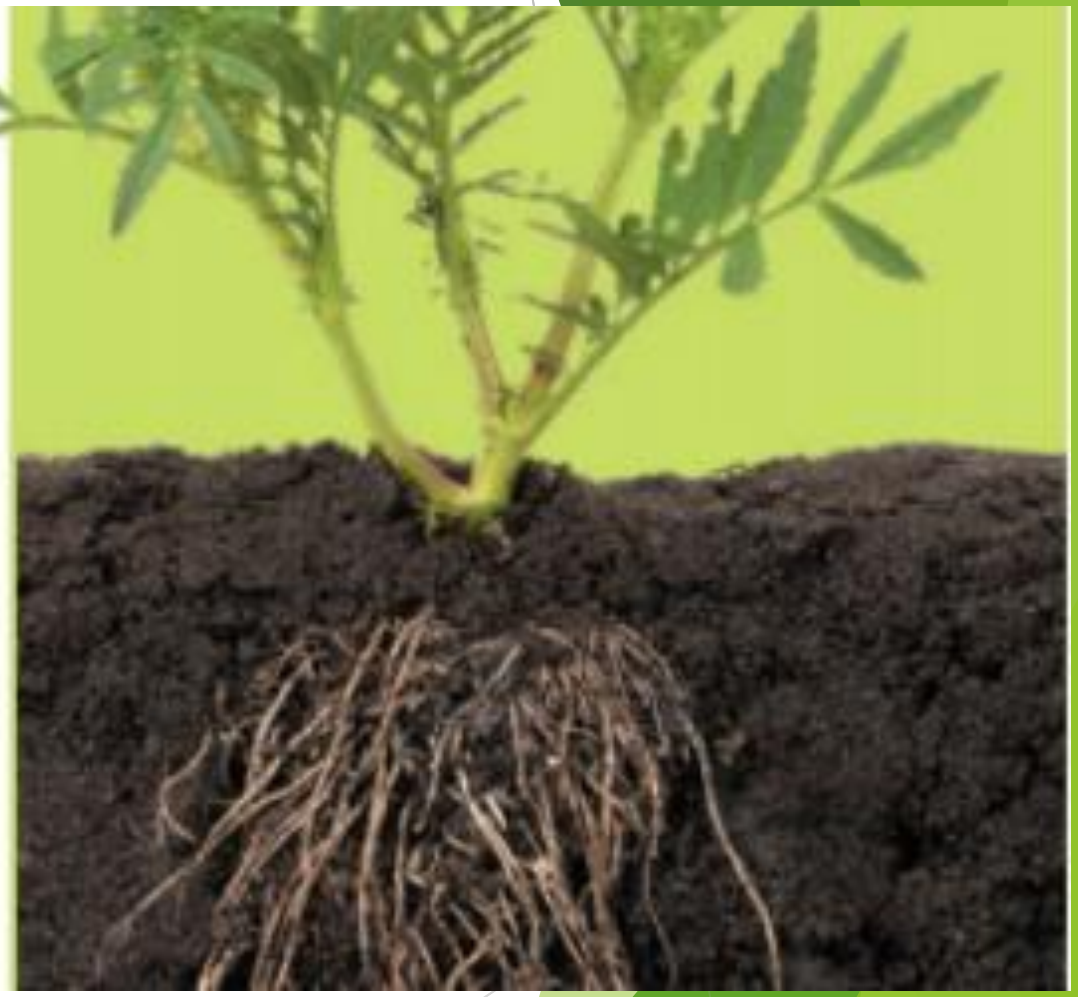

A plant has roots that grow into the soil. The **roots** hold the plant in place. They take in water from the soil. They take in other things from the soil that the plant needs.

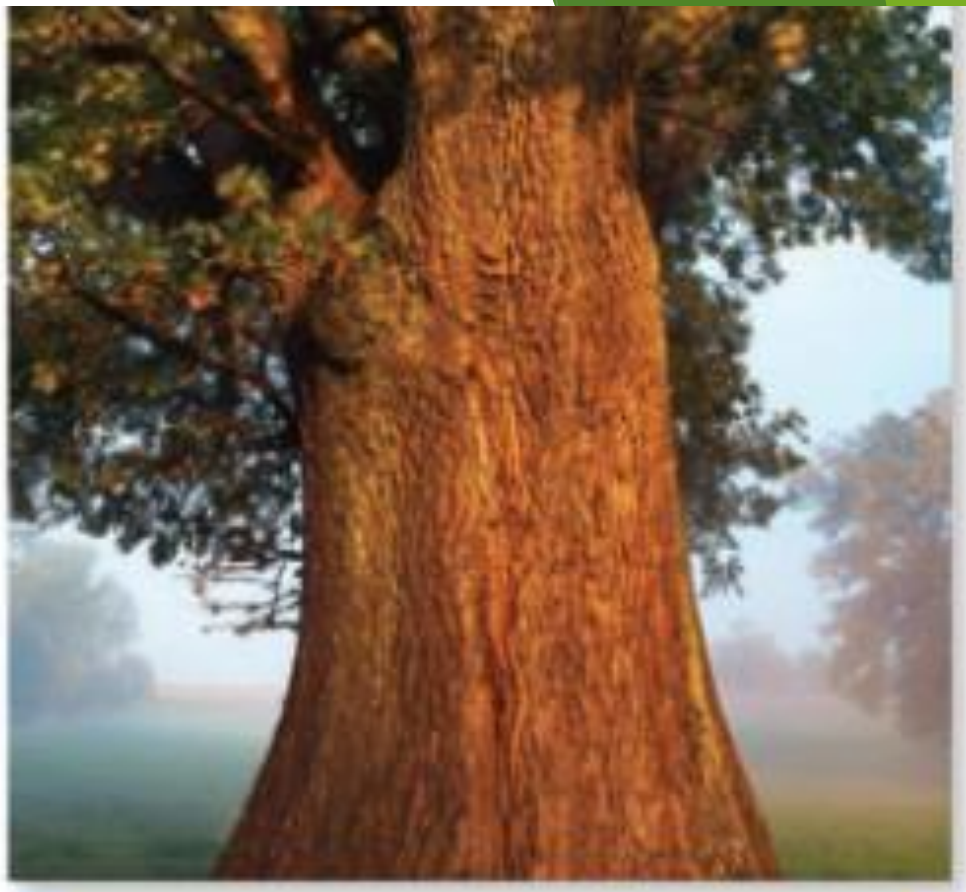

The **stem** holds up the plant. It takes water from the roots to the other parts of the plant.

A flower has a thin, soft stem. A tree has a thick, woody stem, called a trunk.

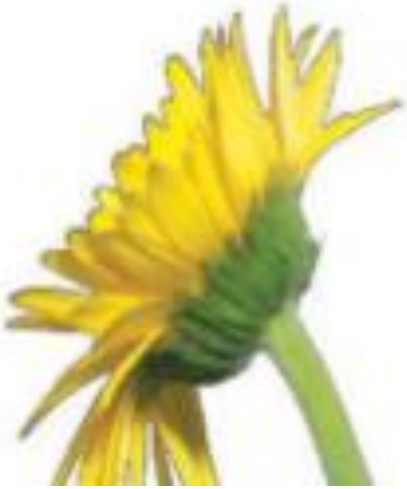

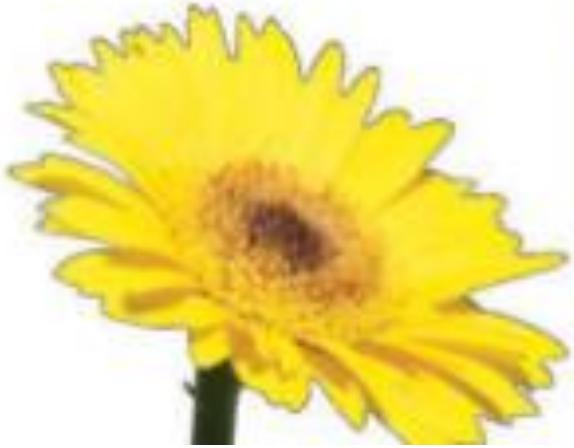

▶ Draw a triangle around the roots of the bean plant. Draw a circle

Flowers, Seeds, and Fruit

Many plants have flowers. A **flower** is a plant part that makes seeds. A new plant may grow from a **seed**. The new plant will look like the plant that made the seed.

Many flowers grow into fruits. A **fruit** holds seeds.

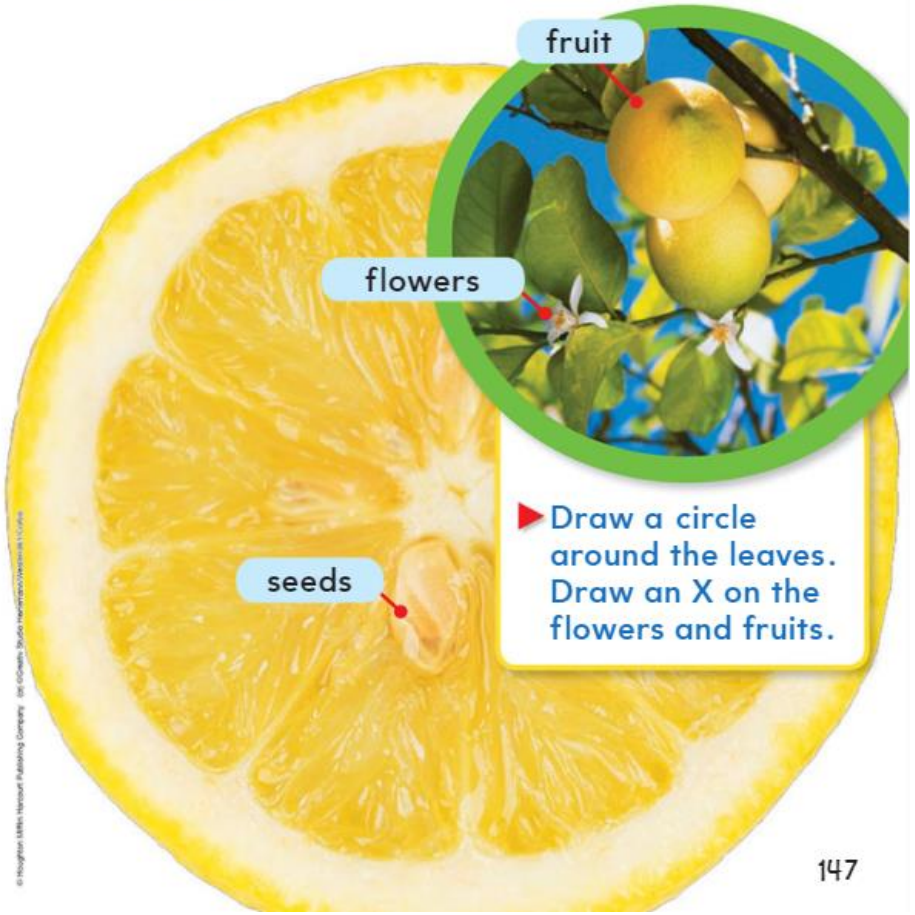

▶ Draw a circle around the leaves. Draw an X on the flowers and fruits.

A **leaf** is a plant part that makes food for the plant. It uses light, air, and water.

Active Reading

Find the sentence that tells the meaning of **leaf**. Draw a line under the sentence.

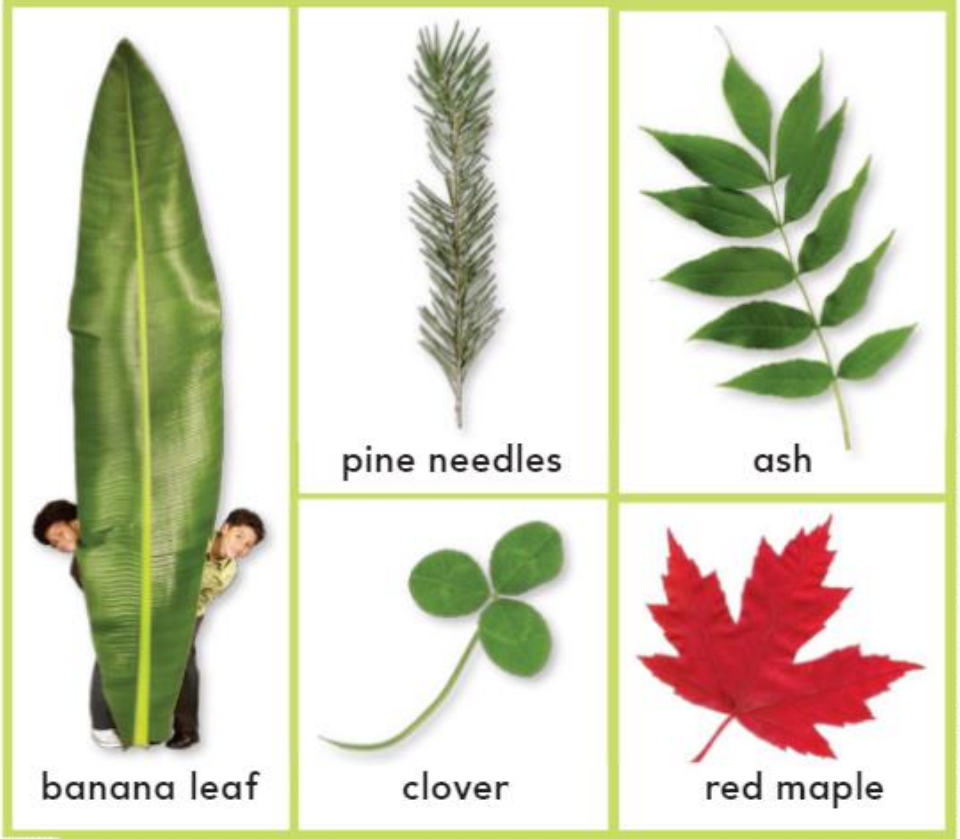

Leaves can be different shapes and sizes.

Activity 1

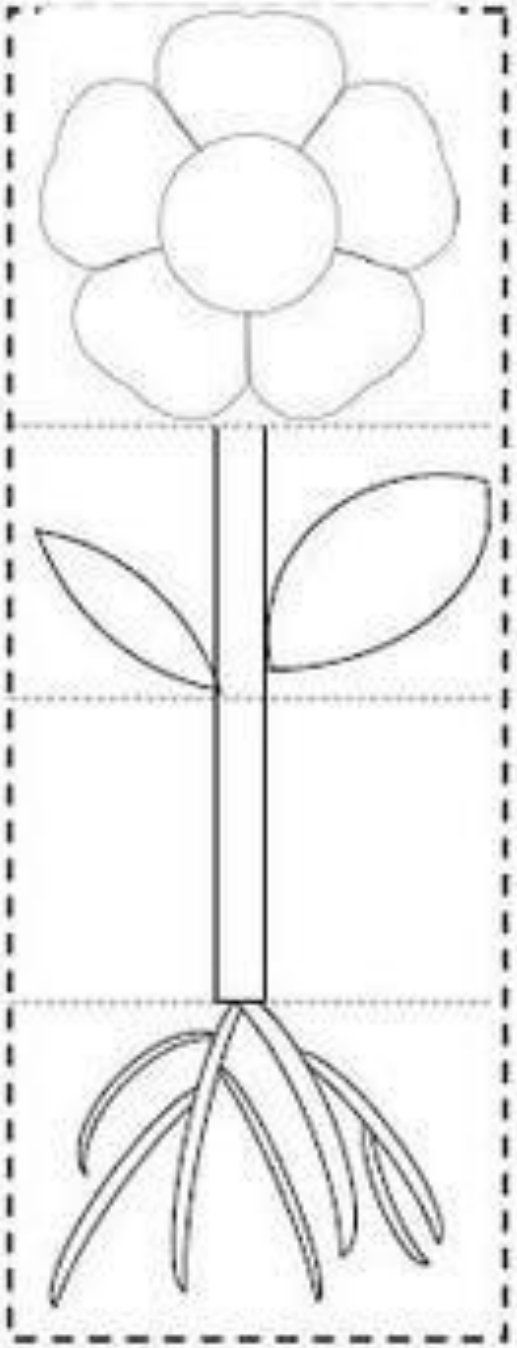

1-Students will draw a model of a plant and will draw the parts of a plant.

2- write the functions of plant parts.

stem

roots

leaves

flower

Activity 2

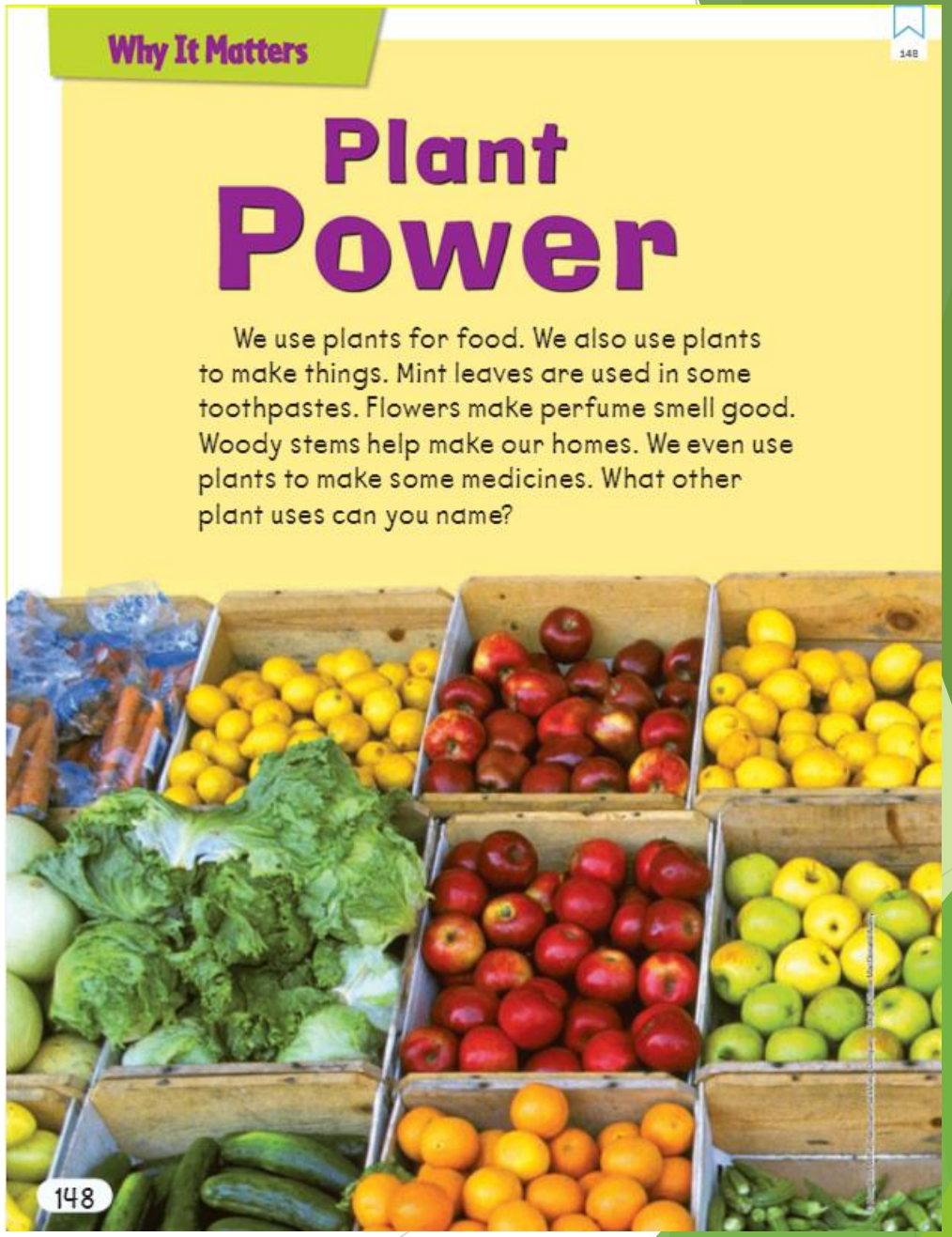

Students will collect two leaves and will write the uses.

Why It Matters

148

Plant Power

We use plants for food. We also use plants to make things. Mint leaves are used in some toothpastes. Flowers make perfume smell good. Woody stems help make our homes. We even use plants to make some medicines. What other plant uses can you name?

148

Plenary

- **Complete the Science Fusion Book p. no. 151.**